# MATH SUPERSTARS – 5

## Saturn, IV

*Name:* _____

*(This shows my own thinking.)*

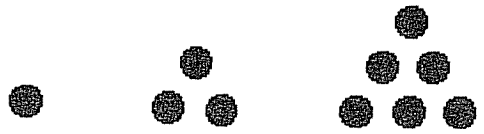

★★★ 1. One, three, and six are triangular numbers. List all the other triangular numbers up to 36.

Answer: _____

★★ 2. Jennifer earns $5.25 an hour. Starting Monday she will get a raise to $5.85 an hour. She works 40 hours each week. How much more will she make next week than she made last week?

Answer: _____

★★ 3. A diagonal joins two vertices of a polygon. Draw all the diagonals in the polygon to the right.

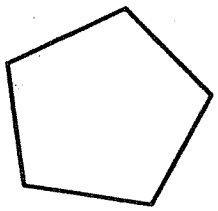

★★ 4. Marti plans to save 25% of the money she makes over the summer washing cars.

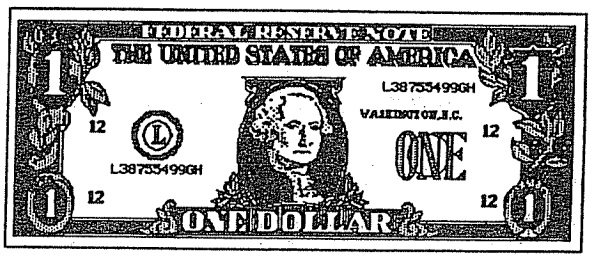


a. Shade in about 25% of the figure to the right to show how much she will save from every dollar she earns.

b. How much will Marti save for each car she washes for $5?

Answer: _____

★★ 5. The Phillips family wants to fence their backyard. They know the yard has a perimeter of 24 meters, and an area of 32 square meters. What is the yard's length and width?

Answers: The length is _____meters, and the width is _____ meters.

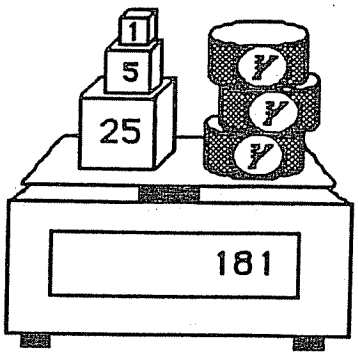

★★★ 6. $Y$ stands for the weight of 1 can of tuna fish on the scale. Find $Y$.

Answer: $Y =$ _____

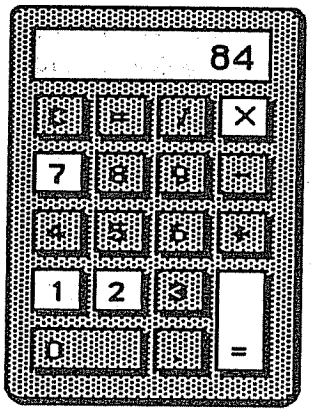

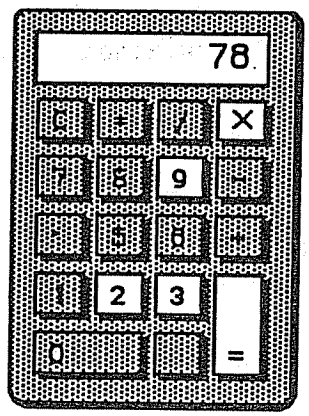

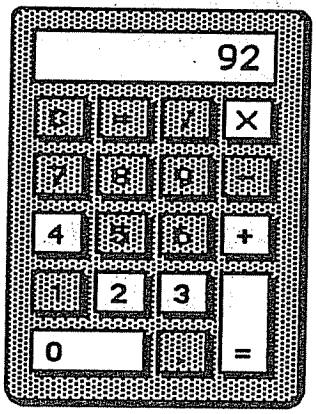

★★★ 7. Write the problems and answers below each calculator:

_____ = _____ _____ = _____ _____ = _____

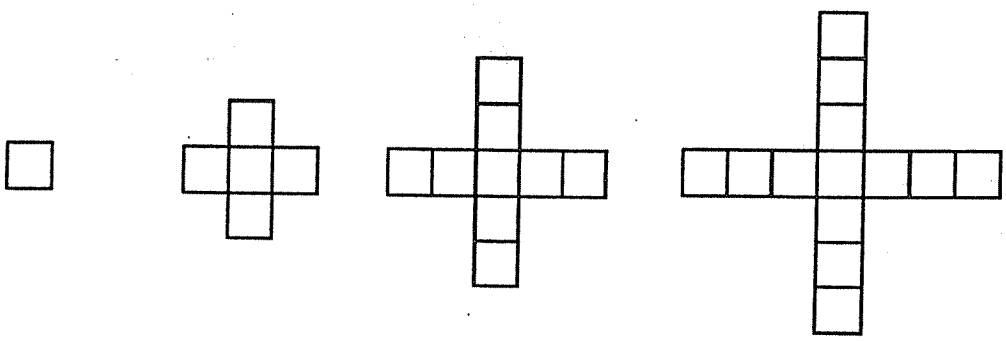

★★★ 8. Look at the pattern below. How many squares would be in the 10th shape in the pattern?

Answer: _____ squares