MATH SUPERSTARS – 2

Earth, VIII

*Name:*_____

(This shows my own thinking.)

★ 1. Look at the calendar. If today is January 21, how many Sundays have passed in this month?

Answer: ____ Sundays

JANUARY

S	M	T	W	Th	F	S
		1	2	3	4	5
6	7	8	9	10	11	12
13	14	15	16	17	18	19
20	21	22	23	24	25	26
27	28	29	30	31		

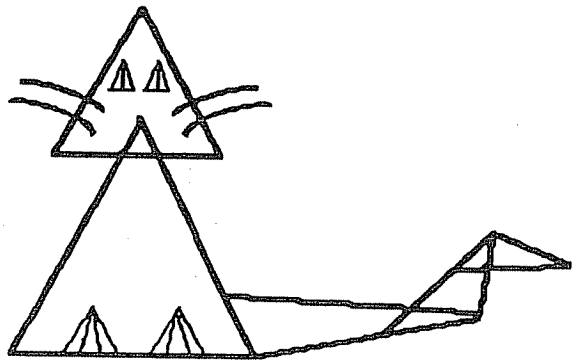

★★★ 2. How many triangles are in the cat picture?

Be careful .... There are more than 25!

Answer: ___ *triangles*

★★★ 3. Look at the pattern. Circle the letter under which the number 52 would go.

A	B	C	D	E
1	2	3	4	5
6	7	8	9	10
11	12	13	14	15
.	.	.	.	.
.	.	.	.	.
.	.	.	.	.

★★★ 4. Find the numbers that go in the boxes.

$$\begin{array}{r} 3\,\square\,5 \\ -\;\;4\;\;\square \\ \hline \square\,2\;\;2 \end{array}$$

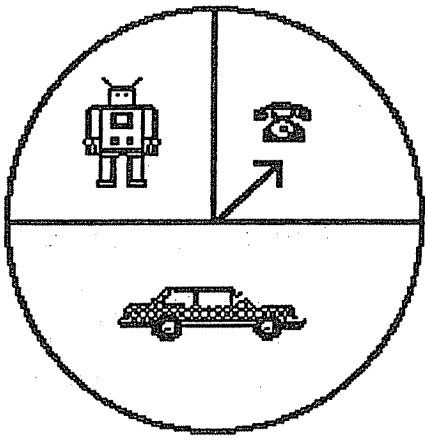

★★★ 5. David is going to spin the spinner for this game. What is the chance he will land on the telephone? Write the answer using a fraction.

Answer: _____

★★★ 6. A fence has 6 poles from one end to the other. The poles are 10 feet apart. How long is the fence?

Answer:_____ feet

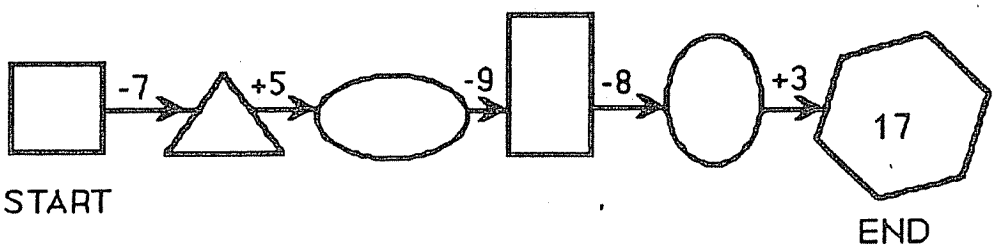

★★★★ 7. Write a number in each empty shape to complete the chain correctly.