MATH SUPERSTARS – 1

Venus, VII

*Name:*_____

(This shows my own thinking.)

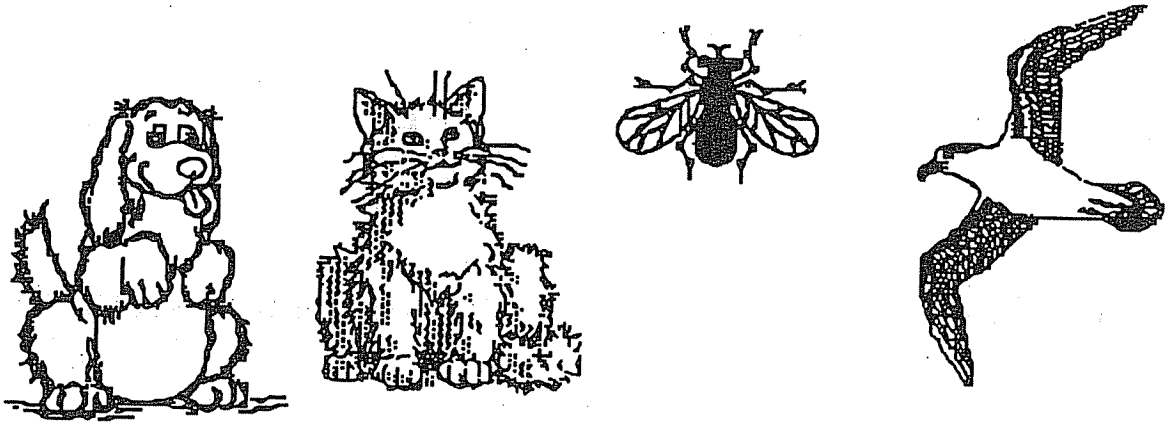

★★★★ 1. The dog ate 9 flies. The cat ate 3 more flies than the dog. The bird ate 2 more flies than the cat.

How many flies did the bird eat? _____

How many flies did all three animals eat? _____

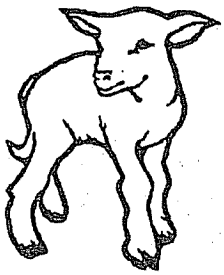

★★ 2. How many legs are on 5 lambs?

Answer: ____ legs

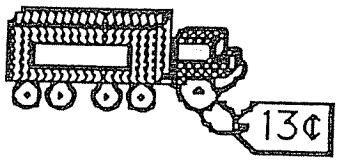

★★★ 3. How many trucks can you buy for 30¢?

Answer: ____ trucks

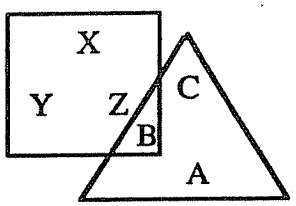

★★★ 4. Which letters are in the triangle?

Answer:_____

★★★ 5. I have 4 tens. My ones digit is 2 more than my tens digit. What number am I?

Answer: _____

★★ 6. Put a + or – in each circle to make a true sentence.

13 ◯ 4 ◯ 8 = 17

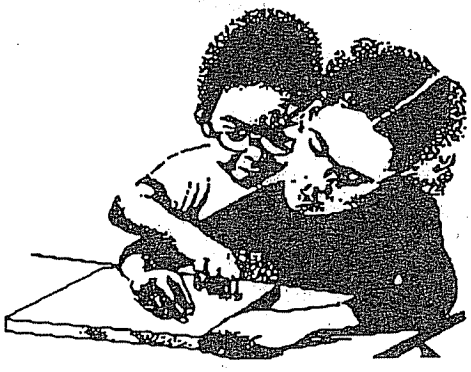

★★★ 7. Tom has half as many pennies as Sue. Sue has 20 pennies. How many pennies does Tom have?

Answer: ____ pennies