MATH SUPERSTARS – 1

Venus, XXII

*Name:*_____

(This shows my own thinking.)

★★ 1. Karen, Joe and Keesha are playing a game.

Karen has 15 points. Keesha has 10 more points than Karen. Joe has 5 points less than Keesha.

How many points do Joe and Keesha have?

Answer: Joe has _____ points.

Keesha has _____ points.

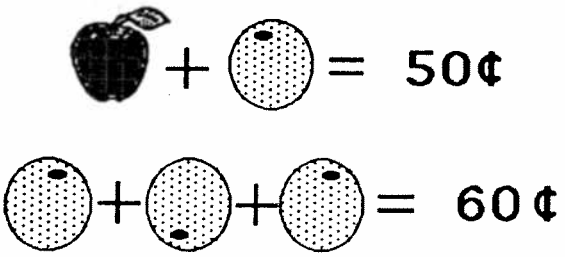

★★★★ 2. How much does an apple cost?

Answer: _____ ¢

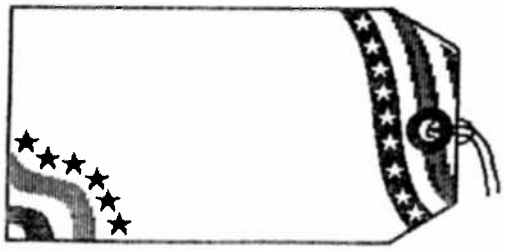

★★★ 3. An angle is a corner where two straight lines meet. How many angles are there in the sale tag to the right?

Answer: ____ angles

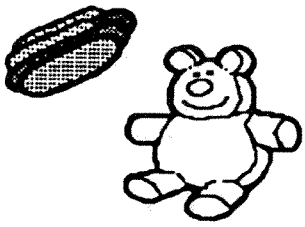

★★★★ 4. Jane, Bill, Tom and Sue went to the school carnival. Jane won 4 prizes. Bill won 2 prizes. Tom did not win a prize. Sue won 6 prizes. Use the key to make the right number of happy faces for each child.

Jane	
Bill	
Tom	
Sue	

Key: 2 prizes = ☺

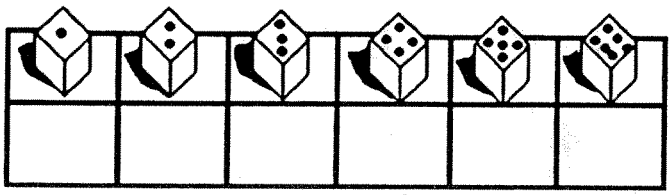

★★★ 5. Roll a die 20 times.
Make a tally mark each time below the face that lands 'up'. Circle the face that comes up most often.

★★★★ 6. Practice adding in your head on the problems below. Find numbers that add to ten. This will make your work easy.

6	7	9	2	5	8	1	3
2	1	8	5	6	9	3	4
8	3	1	5	1	2	7	6
4	9	5	2	4	1	6	8
+1	+2	+3	+3	+7	+4	+2	+7